ASSOCIA IL NUMERO DELLE DITA

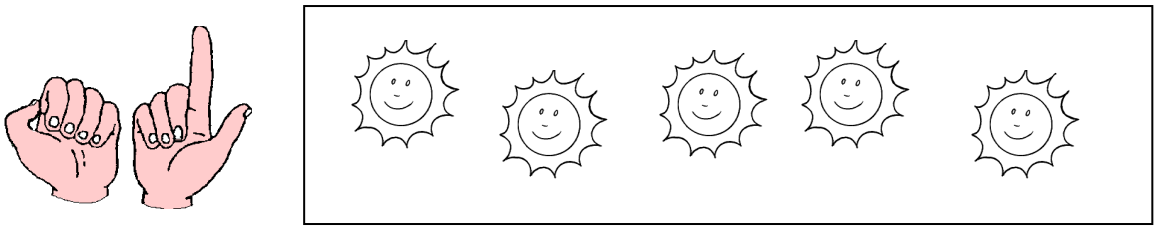

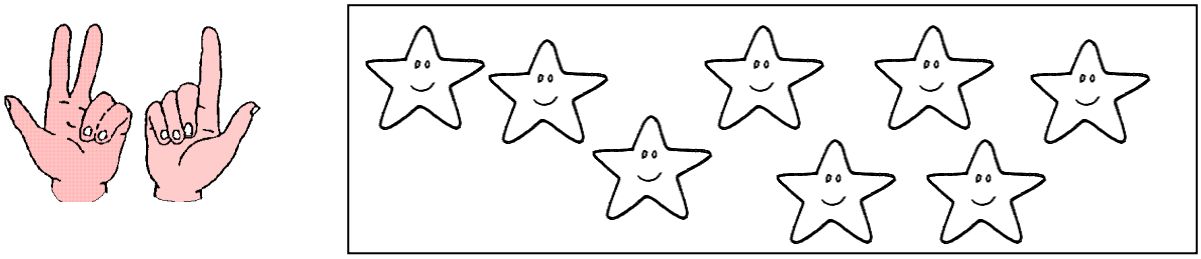

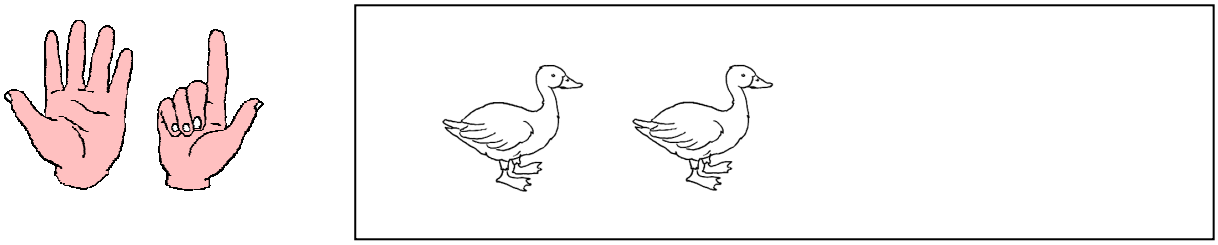

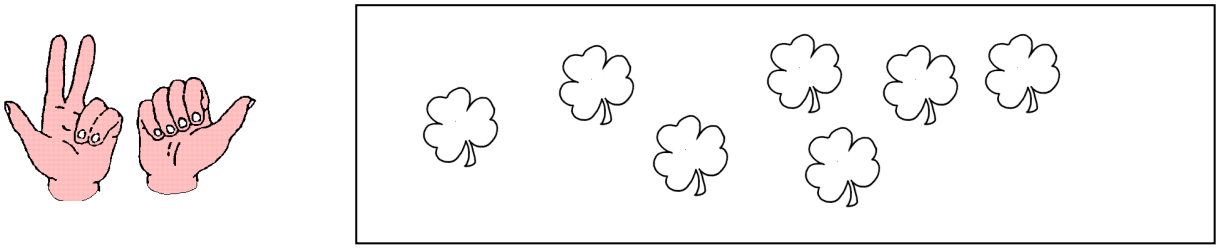

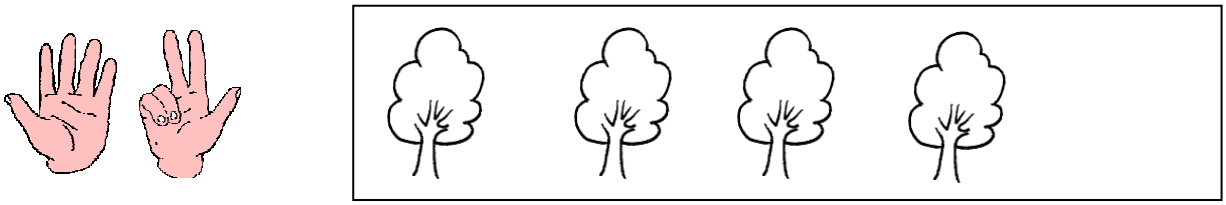

ALLA QUANTITÀ CORRISPONDENTE

ASSOCIA IL NUMERO DELLE DITA

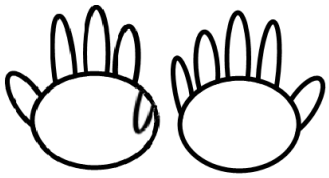

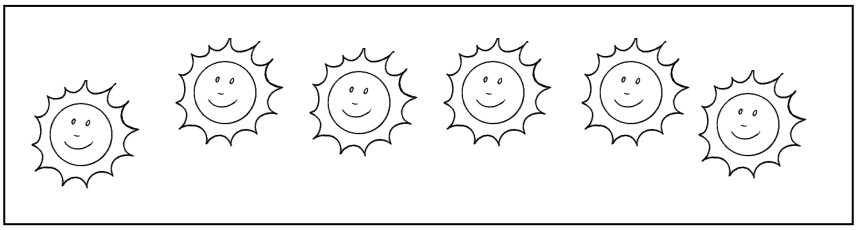

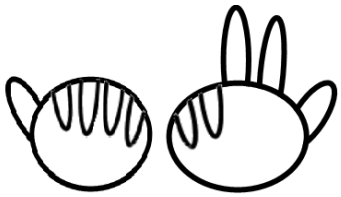

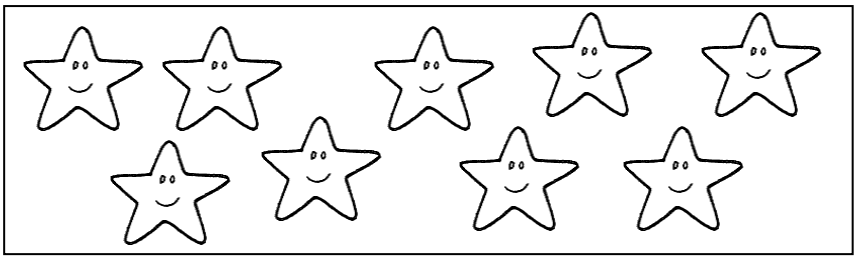

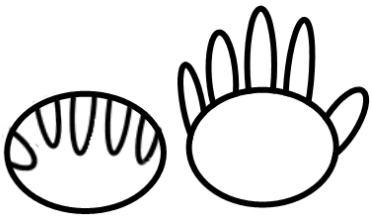

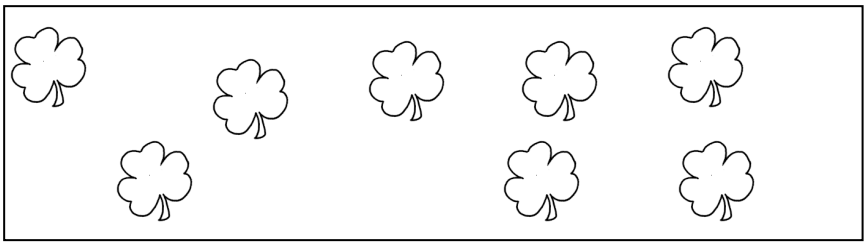

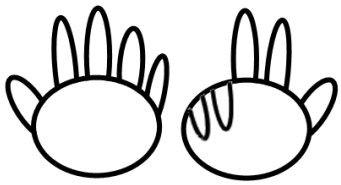

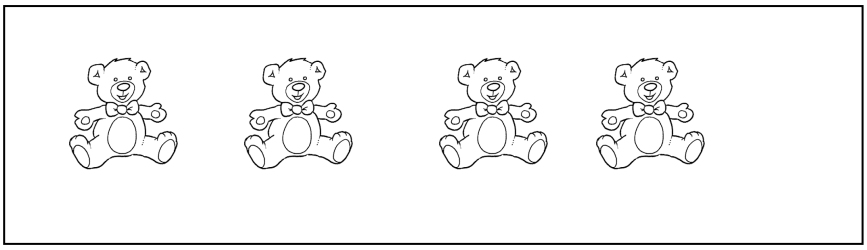

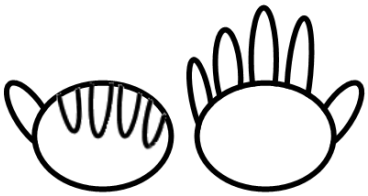

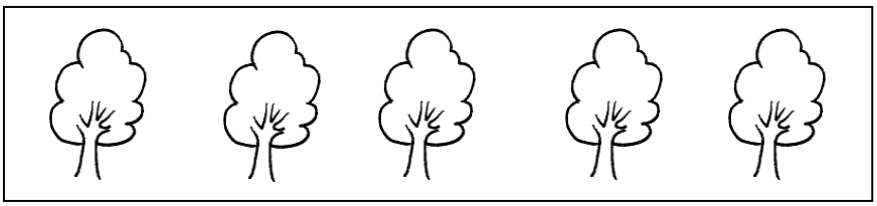

ALLA QUANTITÀ CORRISPONDENTE

METTI UNA X SULLE DITA DA ABBASSARE PER FORMARE IL NUMERO INDICATO

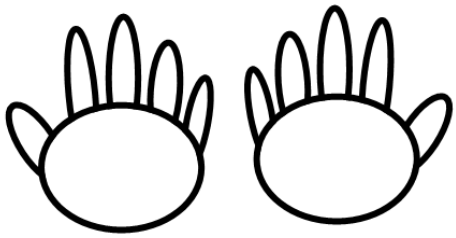	**4**
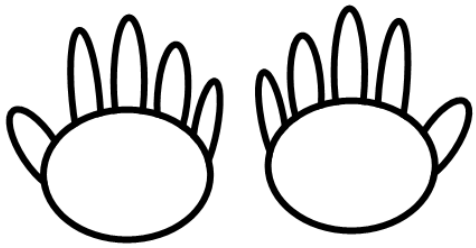	**7**
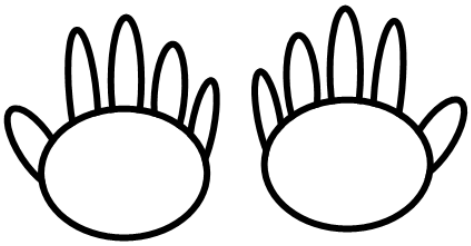	**2**
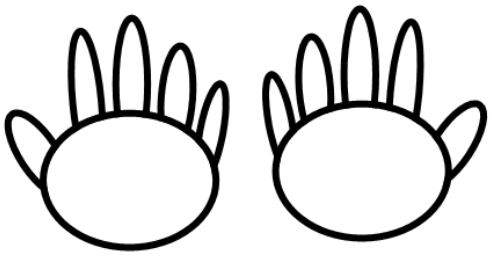	**9**
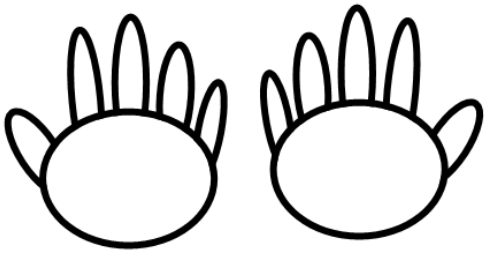	**6**

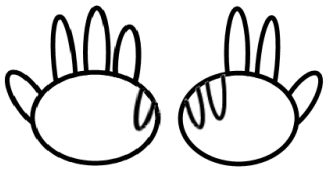

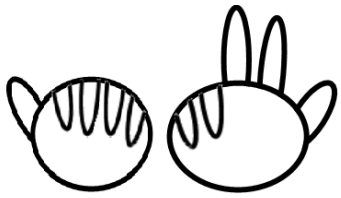

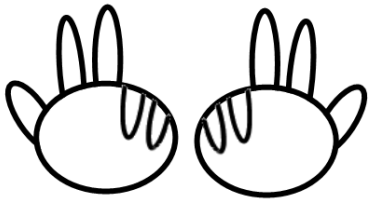

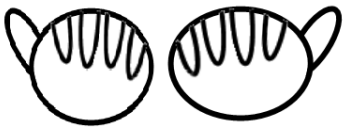

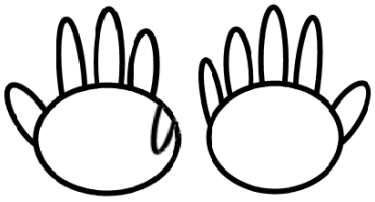

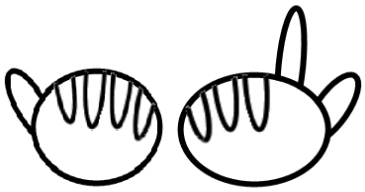

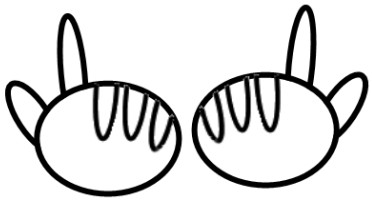

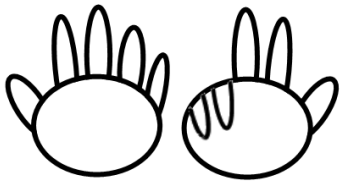

SCRIVI IL NUMERO RAPPRESENTATO DAL CONTAMANI

RAPPRESENTO I NUMERI CON IL CONTAMANI

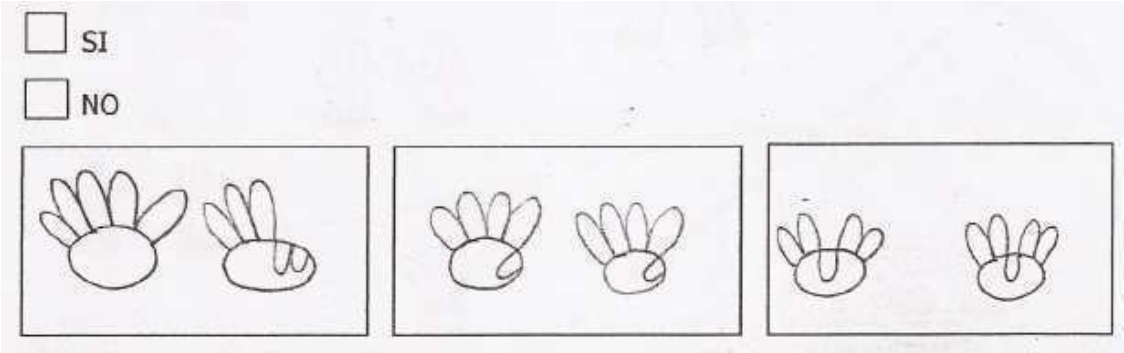

Una bambina ha rappresentato 8 con il contamani: tutti i disegni rappresentano il numero 8? Metti una crocetta su SI o NO e disegna un cerchio sulla figura sbagliata.

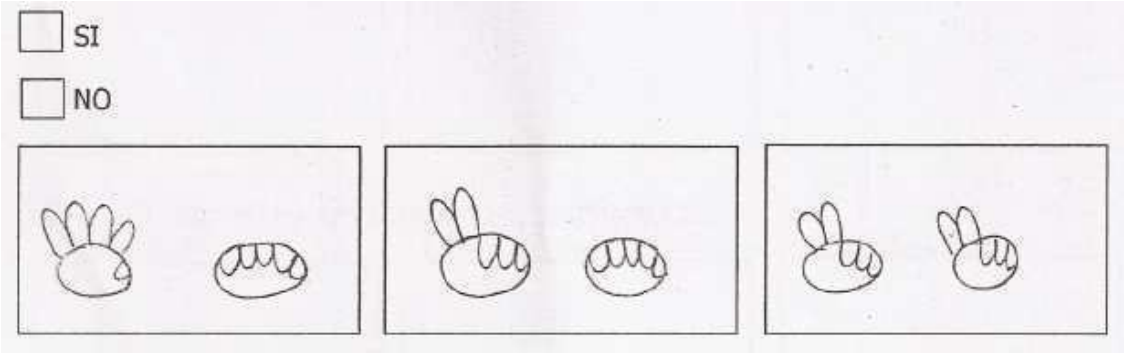

Una bambina ha rappresentato 4 con il contamani: tutti i disegni rappresentano il numero 4? Metti una crocetta su SI o NO e disegna un cerchio sulla figura sbagliata.

c)

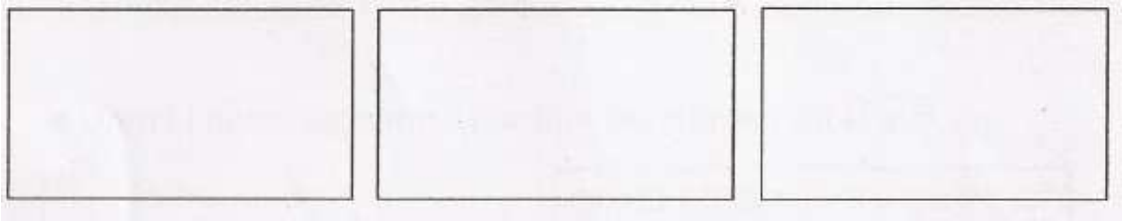

Ora prova tu a rappresentare il 6 in modi diversi.